Matematik

Det lille ekstra

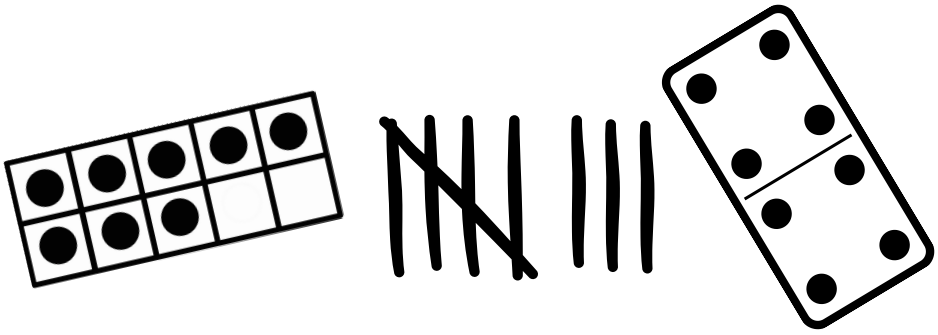

NAVN: _____

KLASSE: _____

0A

©SkoleGuf.com

SYMMETRI
TEGN DEN ANDEN HALVDEL

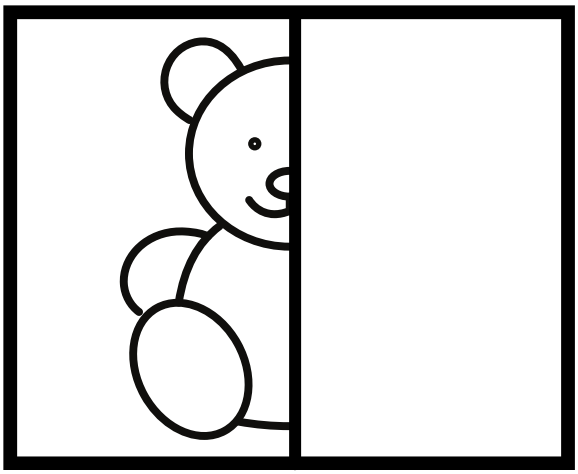

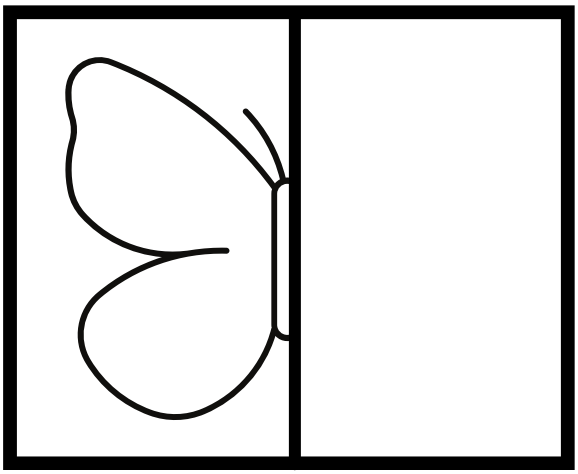

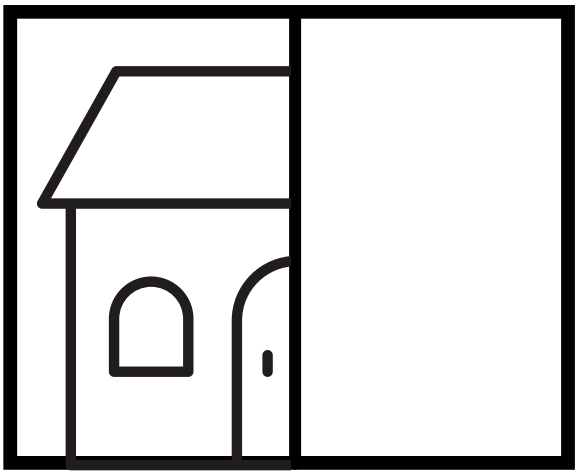

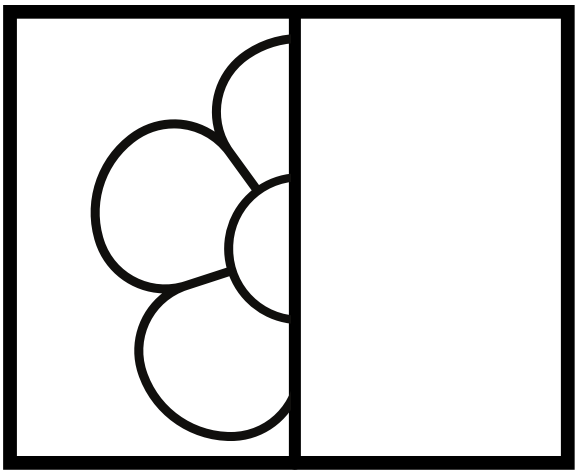

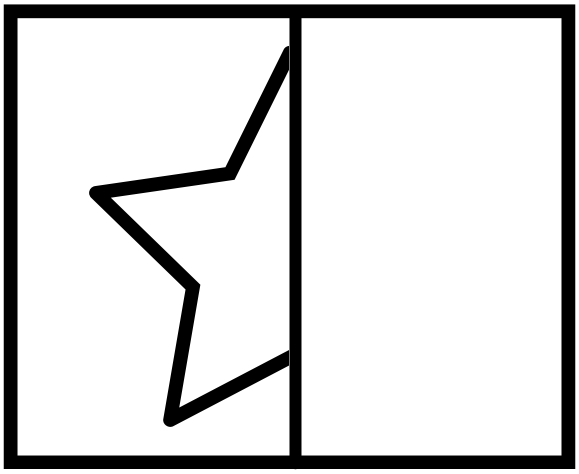

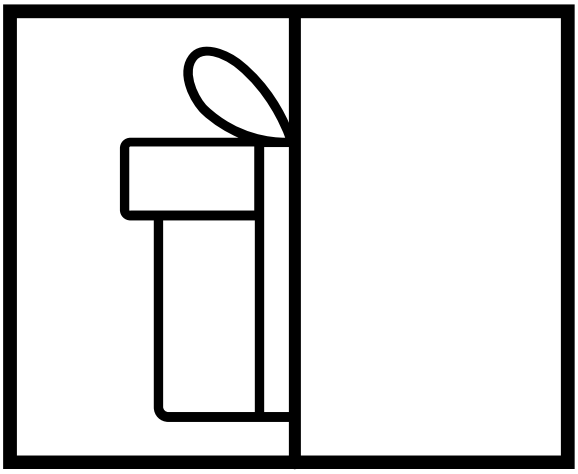

©SkoleGuf.com

FARV ANTAL

3

8

2

5

1

10

4

7

9

6

©SkoleGuf.com

MONSTER

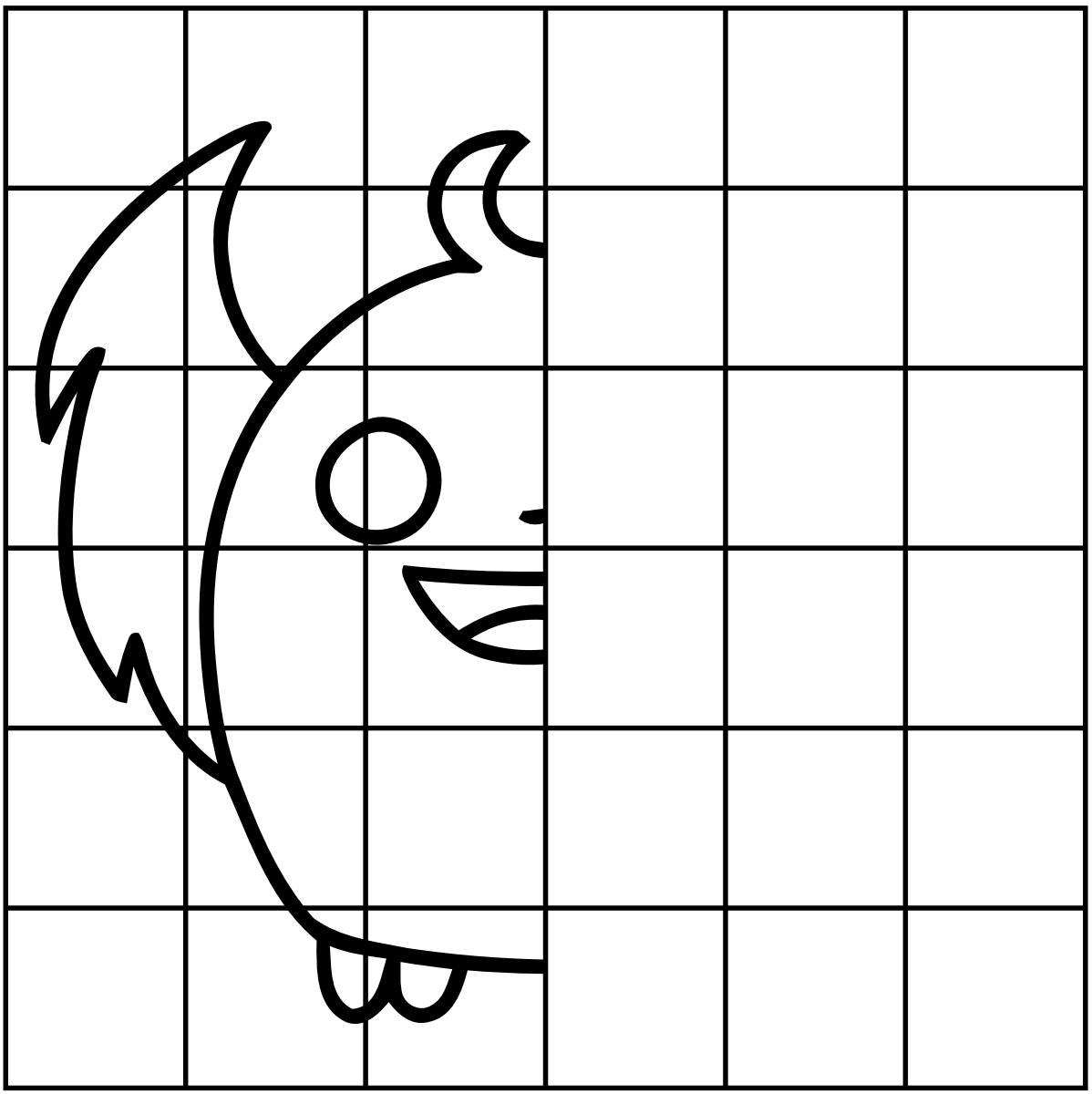

Tegn den anden halvdel af monsteret.

©SkoleGuf.com

HVOR MANGE PRIKKER ER DER?

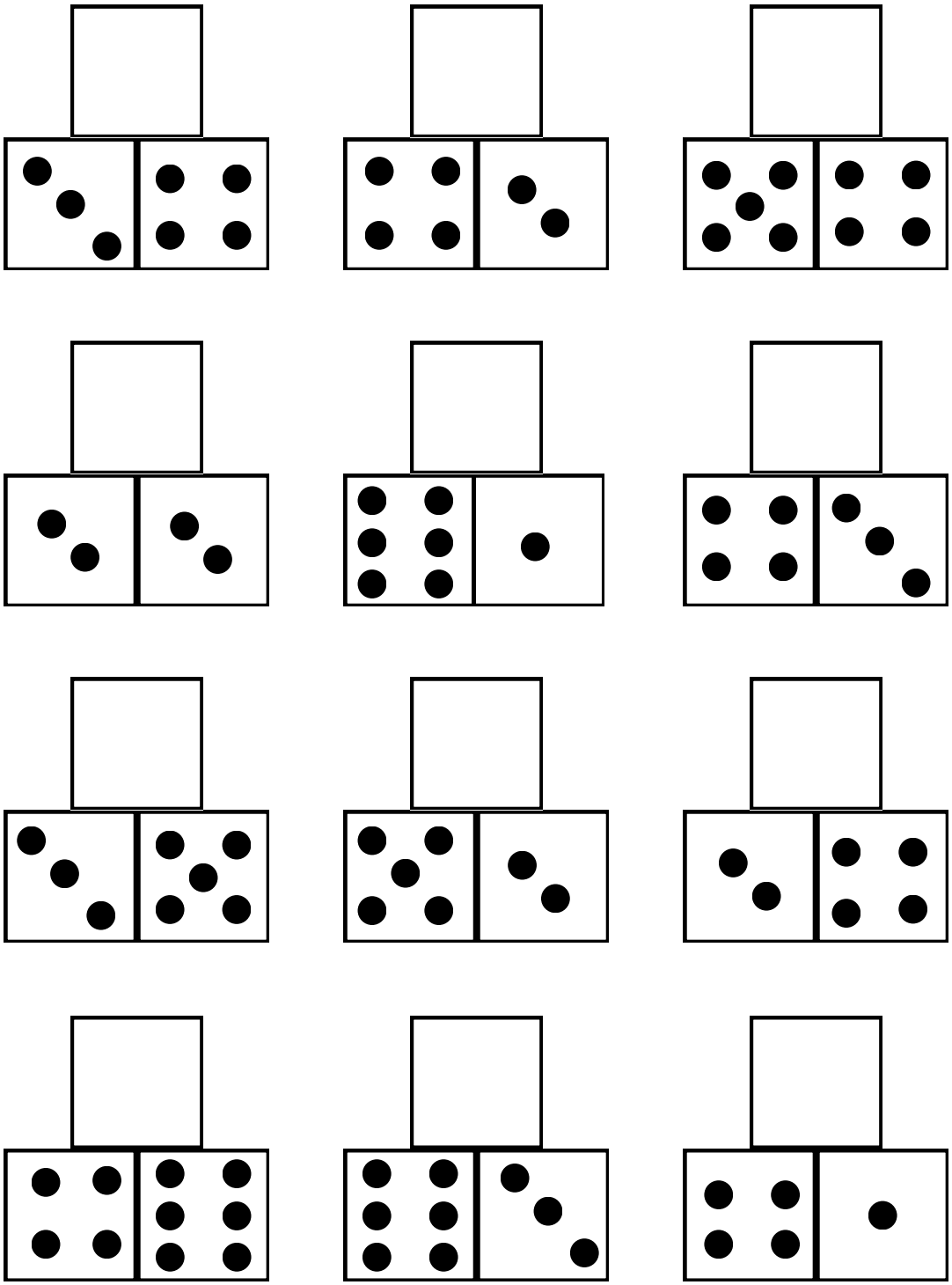

©SkoleGuf.com

FORMER OG FIGURER

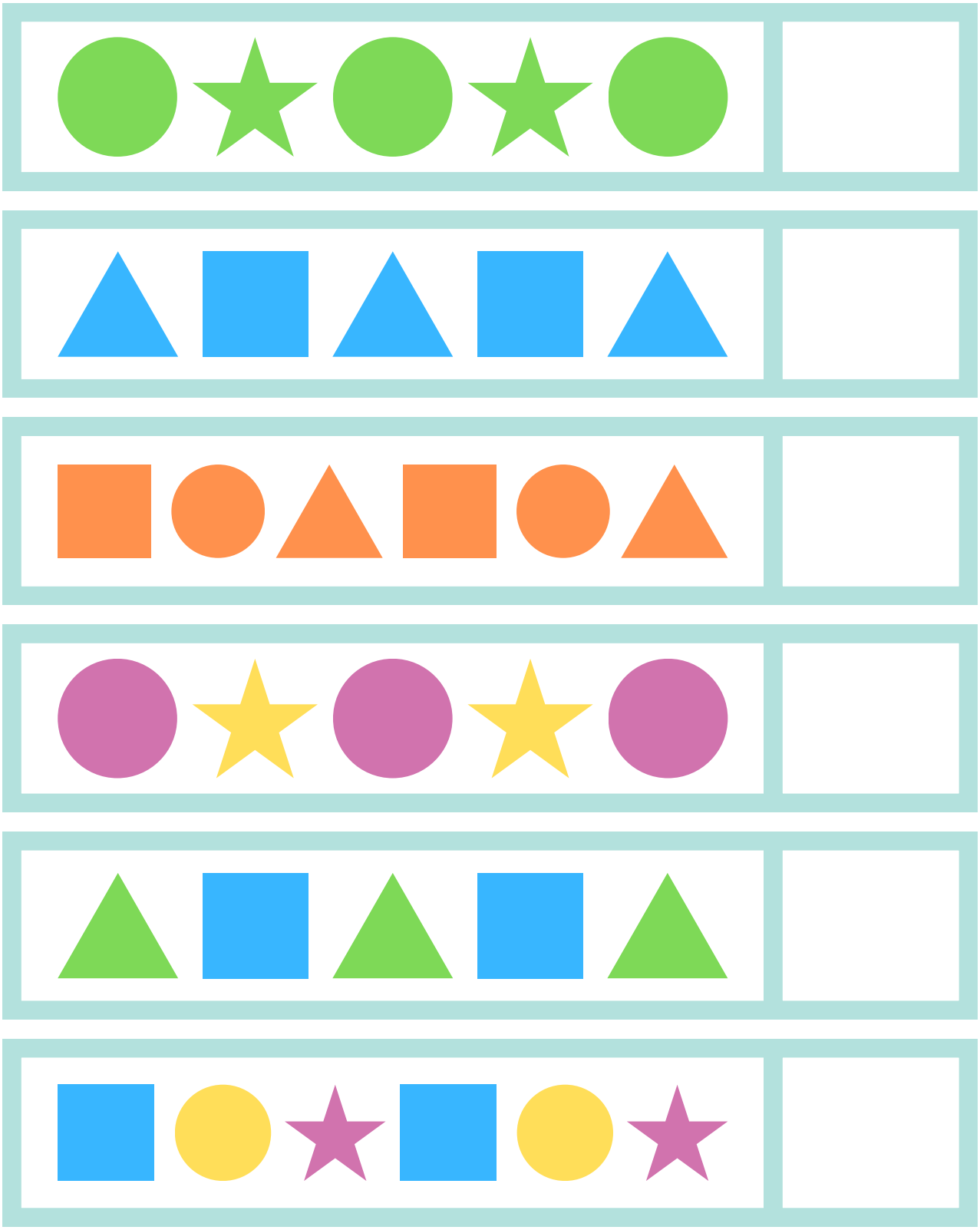

Hvad er den næste figur og farve i mønsteret?

©SkoleGuf.com

HVILKEN TERNING MANGLER?

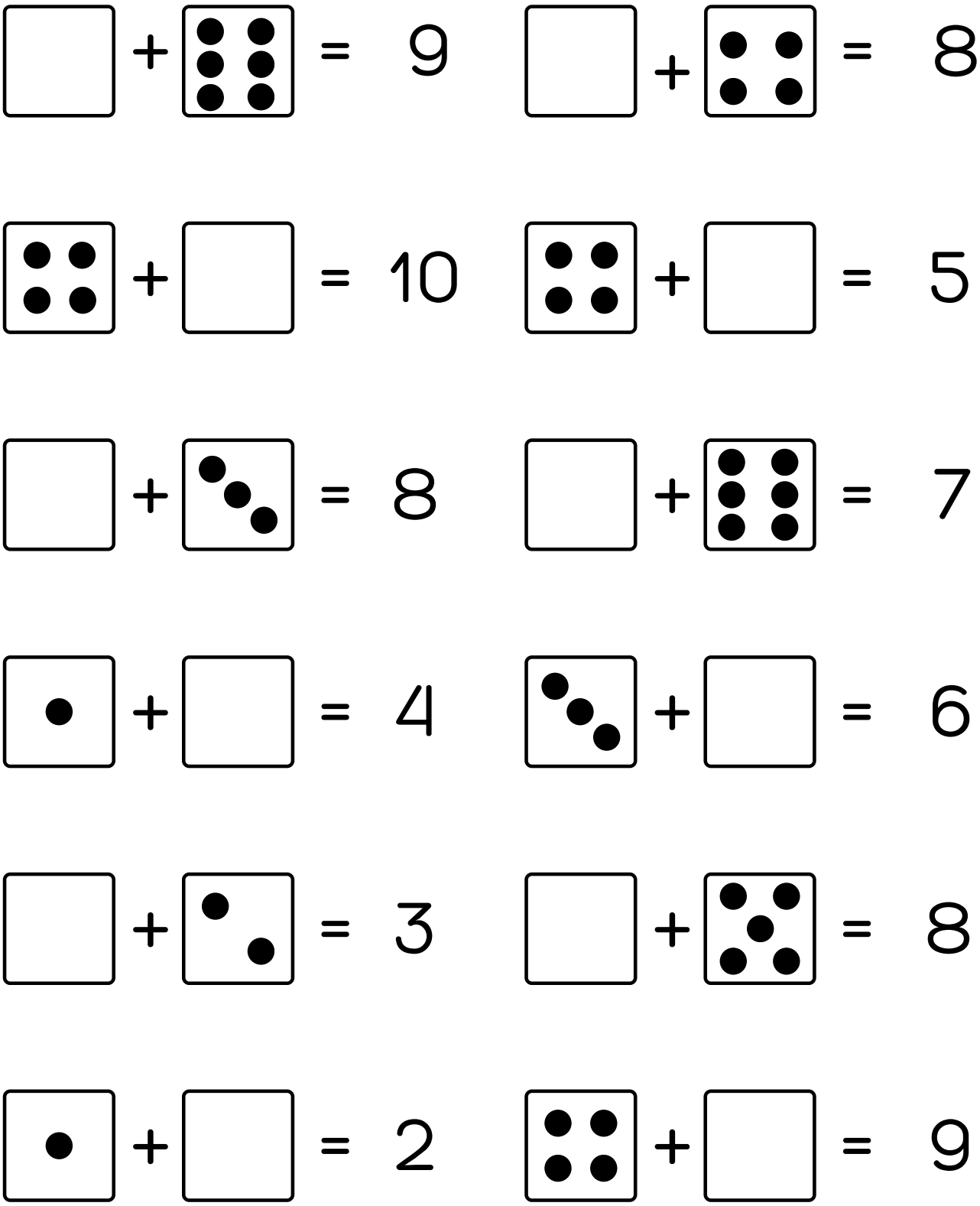

©SkoleGuf.com

FARV

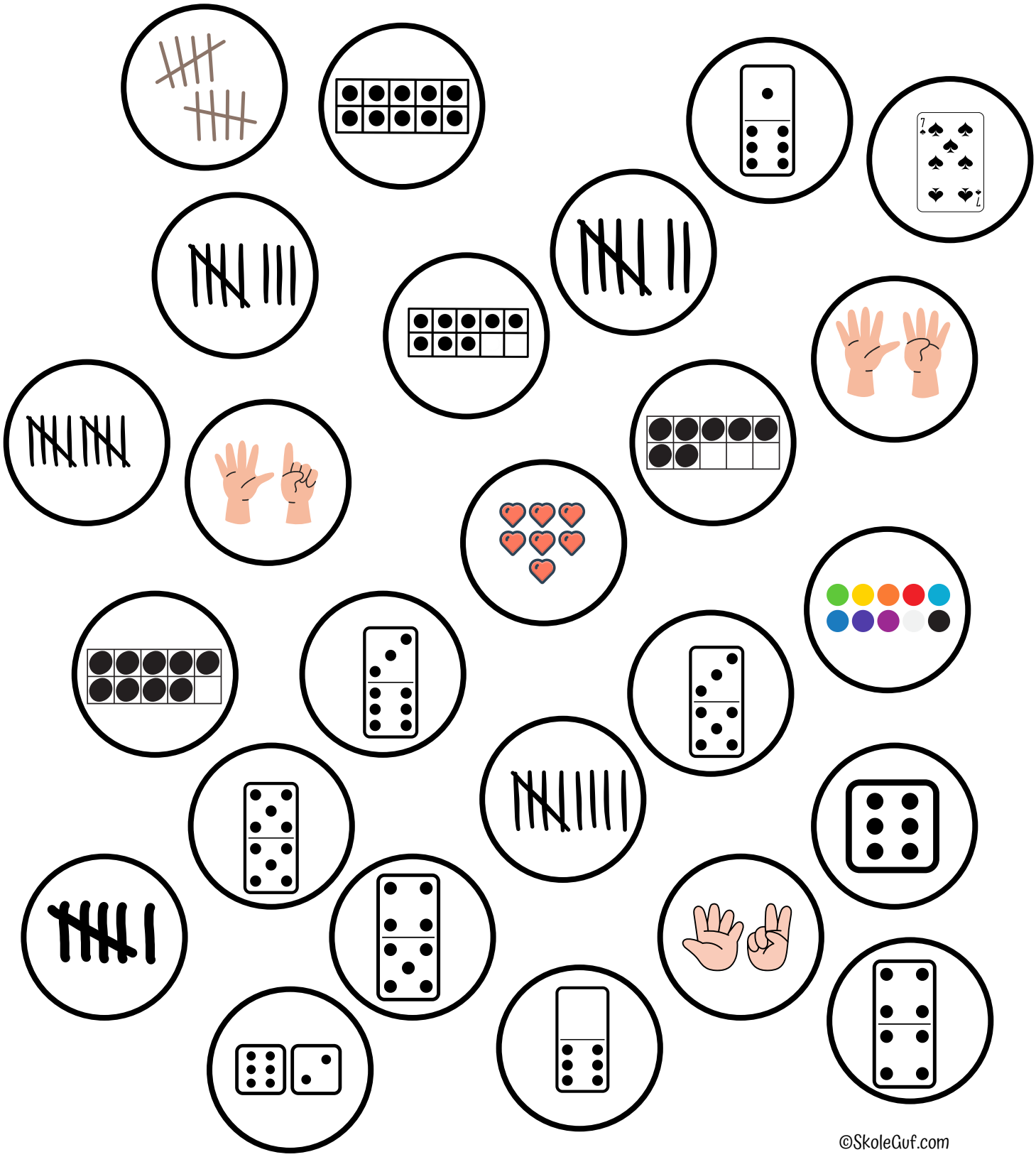

6 7 8 9 10

©SkoleGuf.com

SKRIV ANTAL

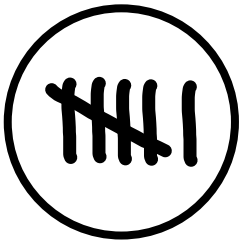
_____

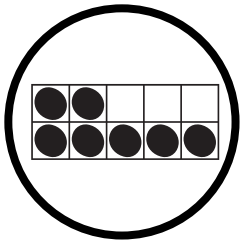
_____

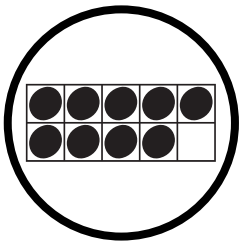
_____

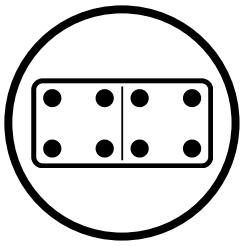
_____

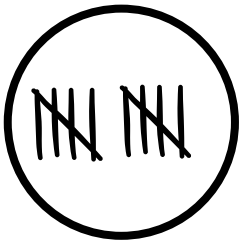
_____

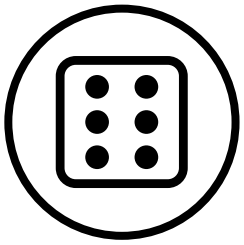
_____

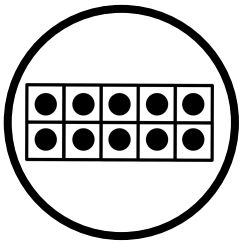
_____

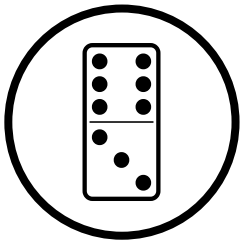
_____

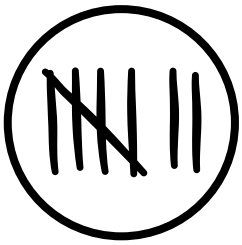
_____

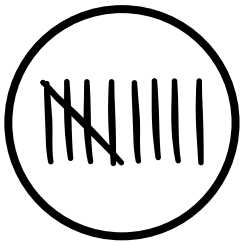
_____

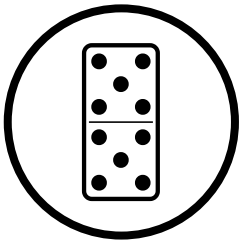
_____

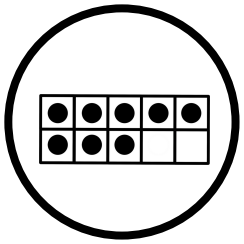
_____

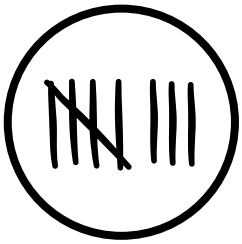
_____

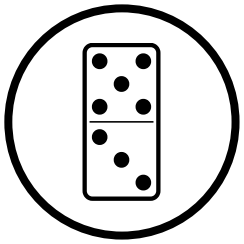
_____

©SkoleGuf.com

SKRIV DE MANGLENDE TAL

1		3	4	
		8		10
	12		14	
16			19	

Matematik
- Det lille ekstra - 0A

Matematikhæfte til 0. klasse fra efterårsferien og frem. Nogle klarer niveauet tidligere end andre.
Det er tænkt som ekstra matematik.
0 står for 0.klasse og A står for første hæfte i serien af ekstraopgaver til de hurtige elever, til de elever, der skal træne ekstra eller til de elever i 1. klasse, som har svært ved det.

God fornøjelse
SkoleGuf.com

Tak for downloading af
vores materiale, som er udarbejdet af SkoleGuf.com

Kopiering må kun finde sted på institutioner eller virksomheder, der har indgået aftale med Copydan Tekst & Node, og kun inden for de rammer, der er nævnt i aftalen.

Illustrationer er fra Canva Uddannelse.

©SkoleGuf.com